Addition and Subtraction Dinosaurs

Cut out the dinosaurs. Complete the calculation on each dinosaur and then sort them by sticking their answer onto the correct island. You may wish to work out the answers on the squared paper.

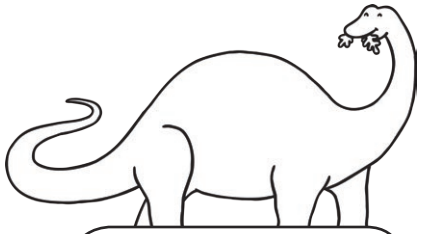

32 + 65 = ___

twinkl.com

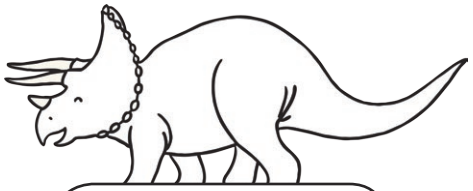

53 - 38 = ___

twinkl.com

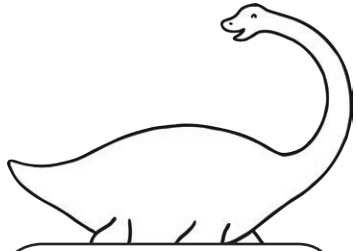

51+ 6 = ____

twinkl.com

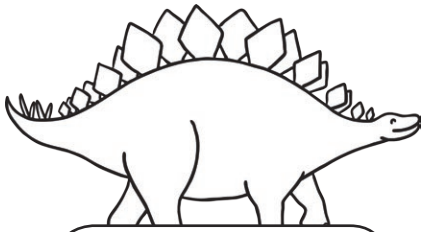

48 - 32 = ____

twinkl.com

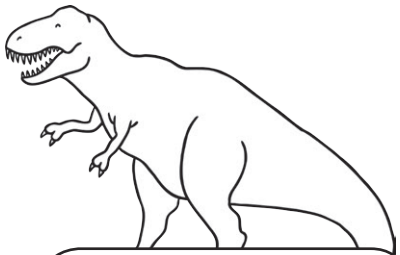

17 + 74 = ____

twinkl.com

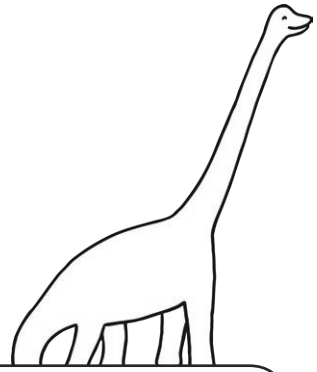

80 - 15 = ___

twinkl.com

Answer is less than 50

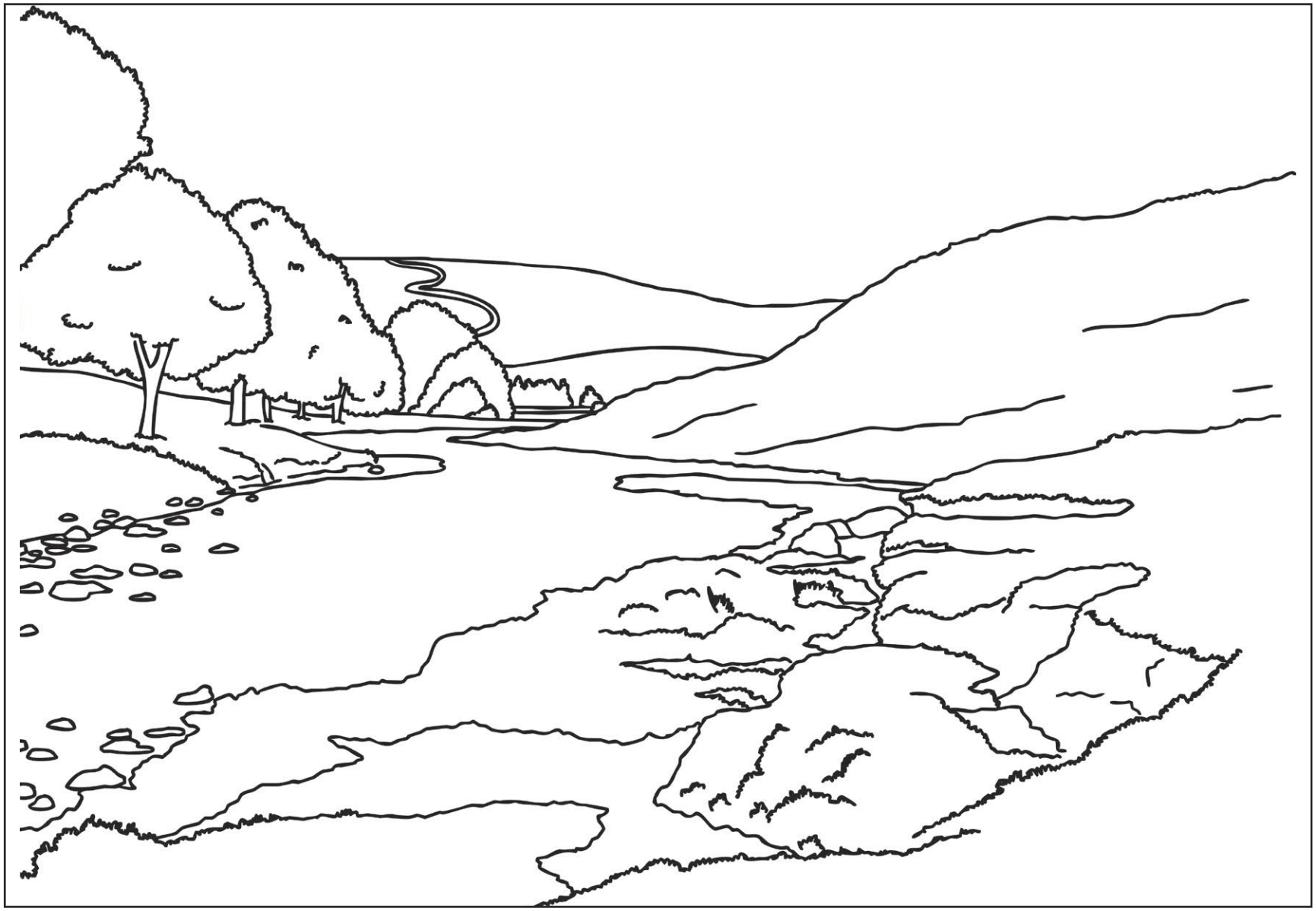

Answer is greater than 50

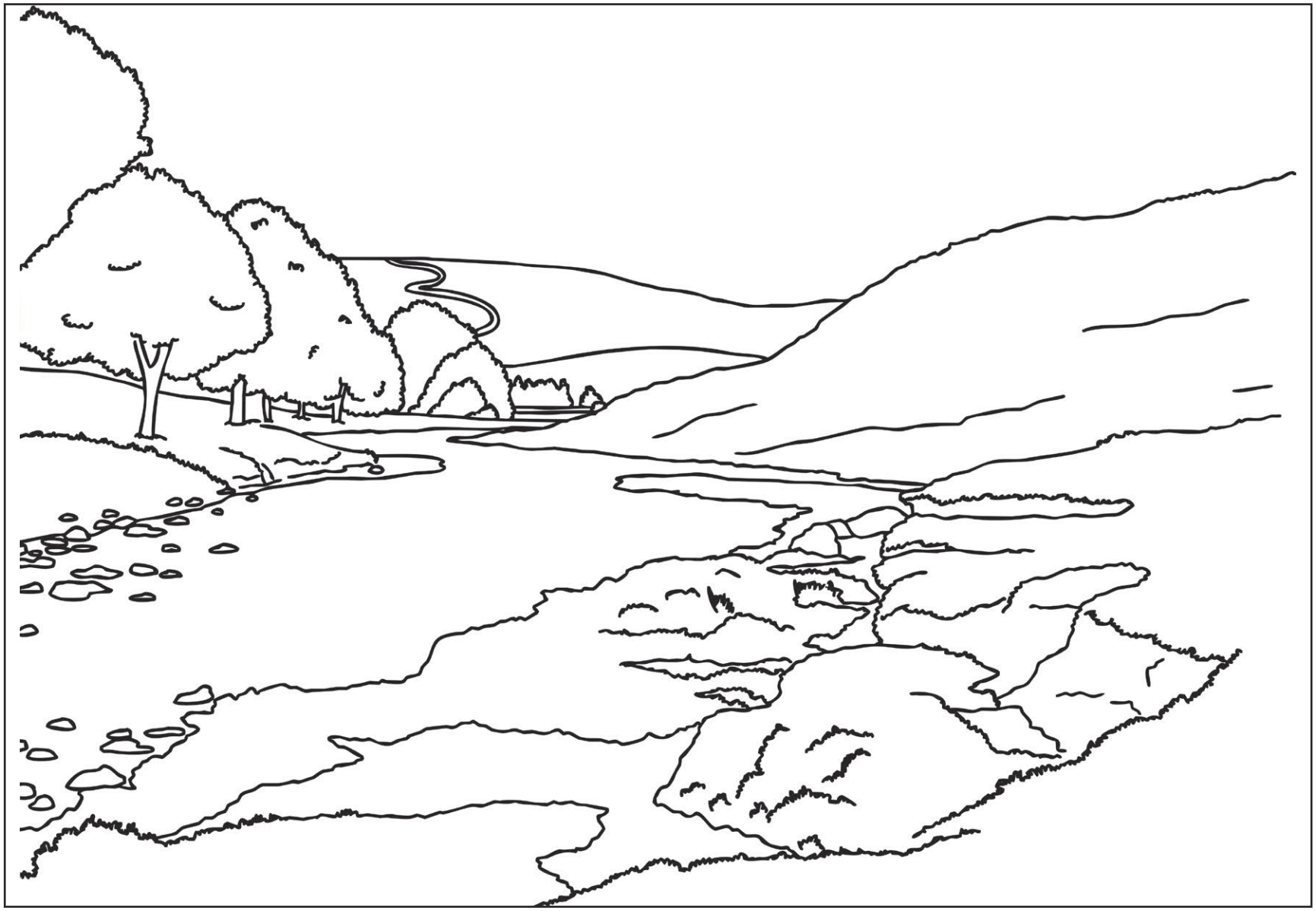

Addition and Subtraction Dinosaurs **Answers**

Cut out the dinosaurs. Complete the calculation on each dinosaur and then sort them by sticking their answer onto the correct island. You may wish to work out the answers on the squared paper.

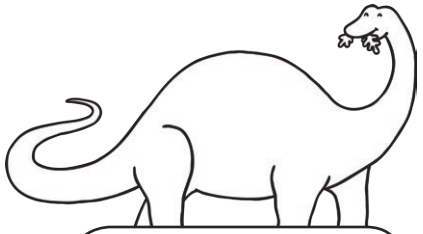

32 + 65 = **97**

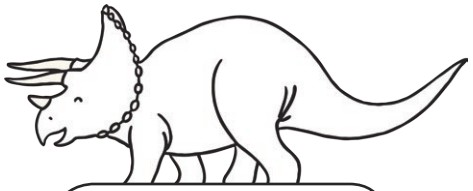

53 - 38 = **15**

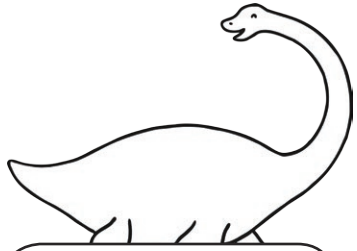

51+ 6 = **57**

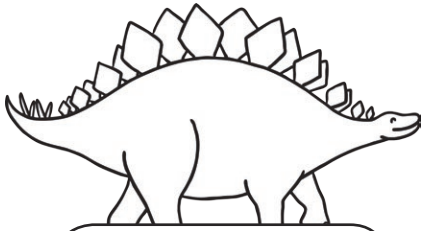

48 - 32 = **16**

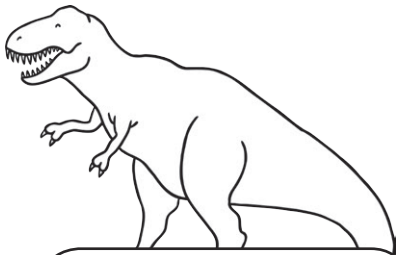

17 + 74 = **91**

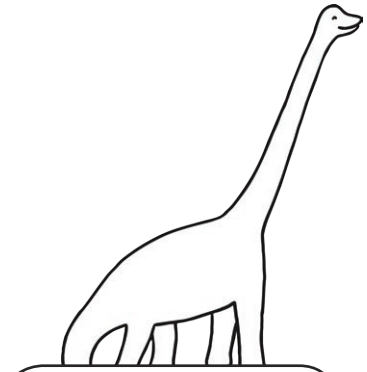

80 - 15 = **65**