Measuring Cylinders 1

How much liquid is there in each cylinder?

1 2 3 4 5 6 7 8

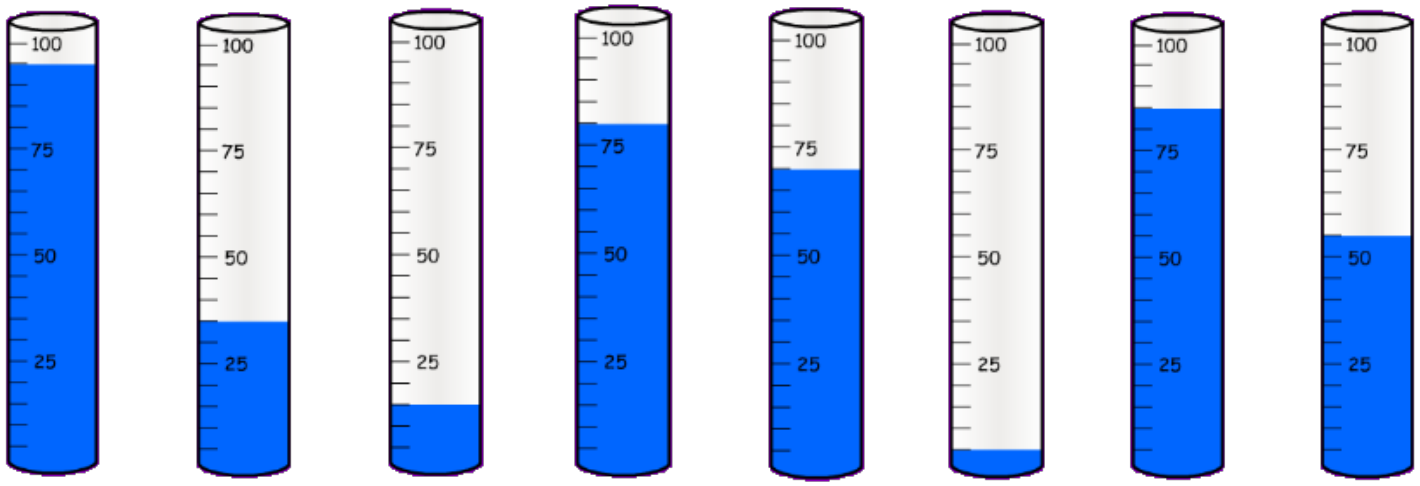

9 10 11 12 13 14 15 16

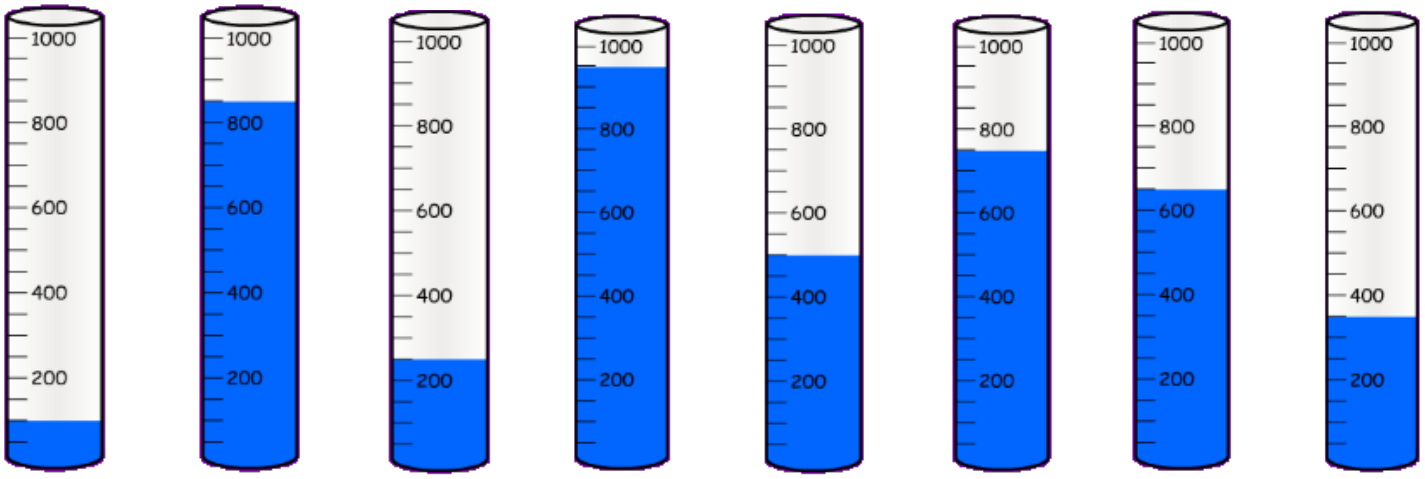

Now find the difference between the amounts in each pair of cylinders.

17 18 19 20

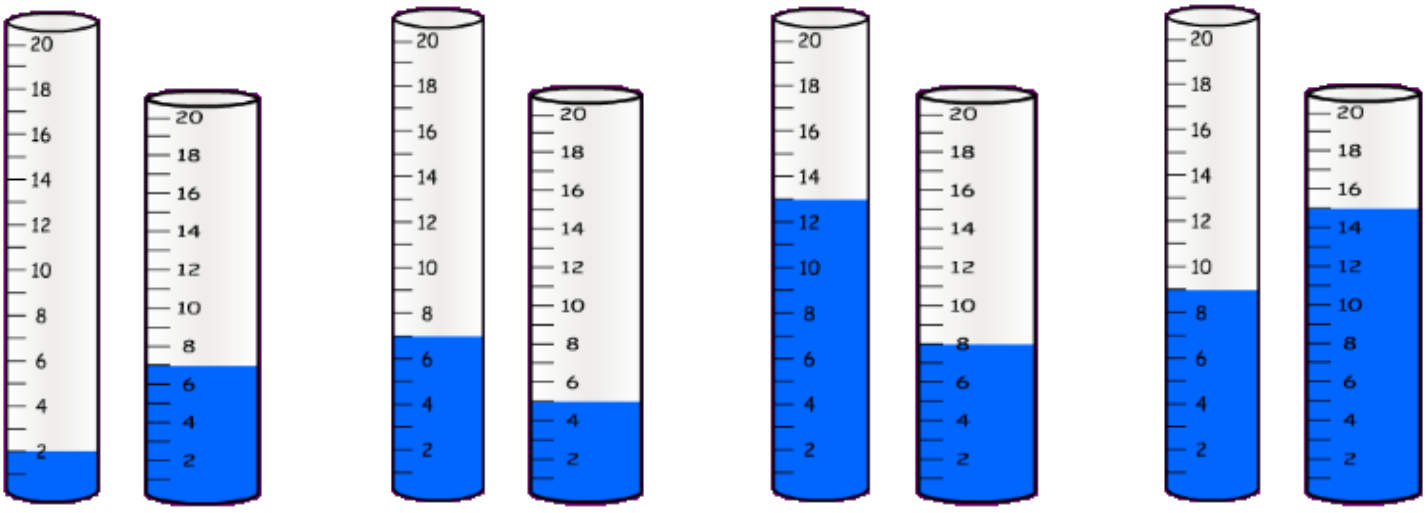