Year 3 Maths practise

Addition

1.				2.				3.				4.			
	1	0	9		4	5	5		1	7	0		5	5	4
+	1	3	9	+	2	8	1	+	2	4	9	+	2	0	9

Subtraction

1.				2.				3.				4.			
	7	8	4		2	0	5		9	6	4		4	3	8
-	2	3	5	-		6	5	-	5	5	8	-	2	7	9

Multiplication

	1	5
	×	6

	9	7
	×	9

	2	4
	×	7

	2	1
	×	2

	1	6
	×	3

Challenge - Find the missing numbers in the subtraction calculations below:

10.				11.				12.			
	6		9			3	5		8	1	7
-		9	8	-	2	7		-	6		
	2	6			1	6	0			8	9