Group B Introduction to multiplication - Thursday

Can I use objects to make equal groups?

Can you make two equal groups?

Can you make two unequal groups?

Can you make more than two equal groups?

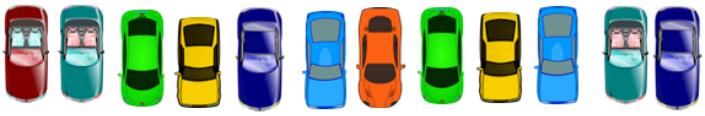

Can you make more than two unequal groups?

Can you make 2 equal groups?

Can you make 3 equal groups?

Can you make 4 equal groups?

Can you make 5 equal groups?

Can you make 6 equal groups?