26/01/21 - Mild
LO: To find missing numbers using percentages of amounts.

Find the whole by using the bar model below to help you.

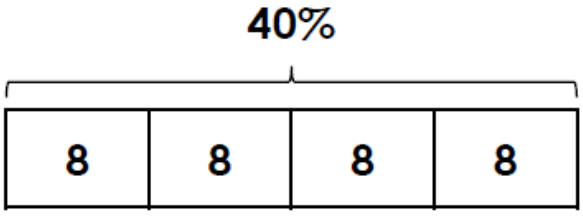

Find the missing values by using the bar model below to help you.

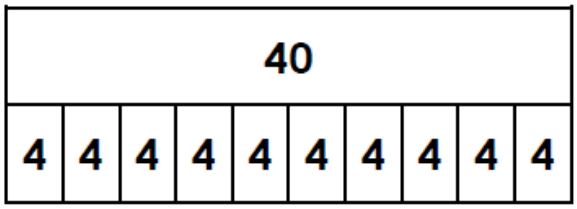

60% of 40 = ☐

☐ of 40 = 32

Trixie uses 70% of a bag of sugar to make cupcakes.

The bag had 200g of sugar when full.

How much sugar did she use?

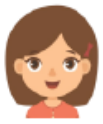

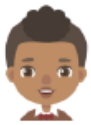

The children disagree about how to find 20% of 60.

Olivia

I've found that 18 = 30%, so 20% must be 12.

I've found that 28 = 40%, so 20% must be 7.

Lucas

Who is correct? Explain why.

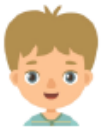

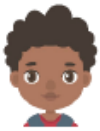

The children disagree about how to find 30% of 400.

Fionn

I've found that 80 = 20%, so 30% must be 240.

I've found that 240 = 60%, so 30% must be 120.

Abdol

Who is correct? Explain why.