02/03/21 - Spicy
LO: To calculate and interpret the mean as an average.

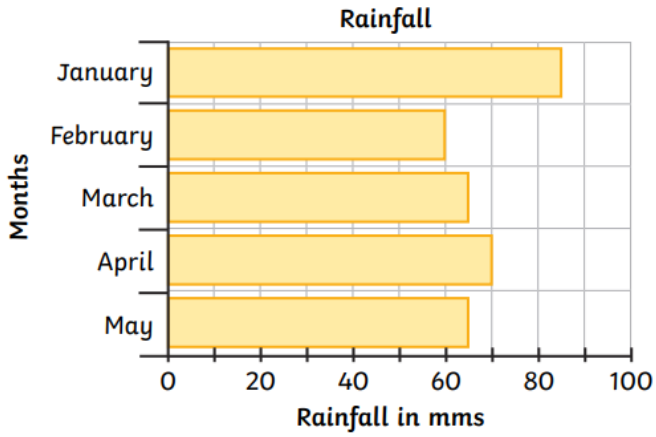

A year 6 class measured the average monthly rainfall outside their school for the first 5 months of the year.

Calculate the mean rainfall for the 5 months.

Each week, Jacob, Emily and Adil record their scores in their spelling test of 20 words.

Find the mean score for each child over the 6 weeks.

	Jacob	Emily	Adil
Week 1	13	18	19
Week 2	20	20	18
Week 3	16	17	20
Week 4	17	18	15
Week 5	10	15	7
Week 6	14	20	17
Mean Score			

Calculate the mean of these numbers.

7.3	12
13.4	8
6	25.3

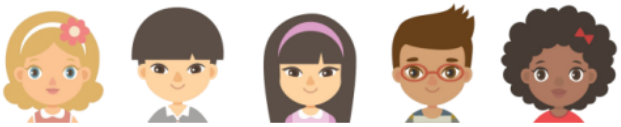

Tick the correct mean of these children's Sports Day scores.

25 23 27 26 29

24 25 26

True or false? The mean of these numbers is 16.

12.4	17	13.1
16.3	18.2	19

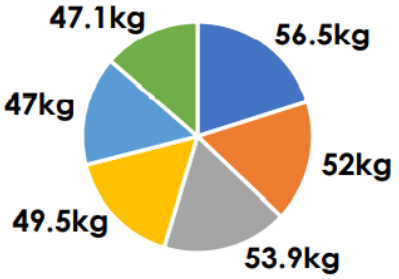

The chart below shows the weight of six different chimpanzees.

What is their mean weight?

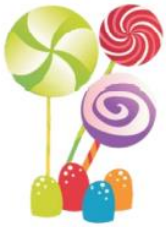

The table below shows how much six friends spent on sweets.

Leon	£1.64
Alice	£0.65
Chloe	£2.33
Noah	£1.62
Jamie	£3.25
Samantha	£2.51

What is the mean amount they spent?

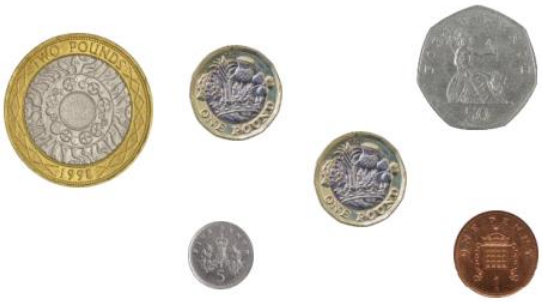

Calculate the mean of these coins.