We are adding using number bonds

1 Complete the additions.

a)

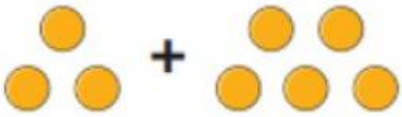

3 + 5 = ☐

b)

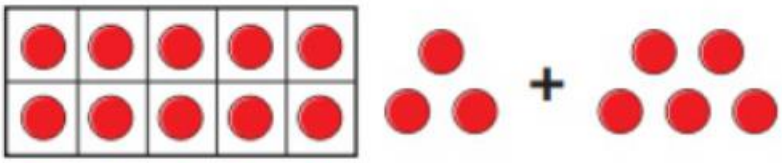

13 + 5 = ☐

c)

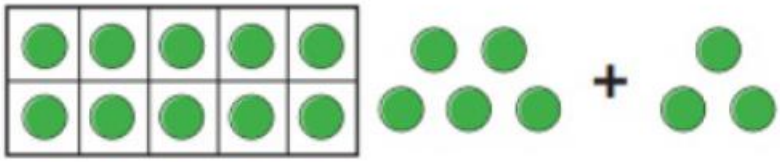

15 + 3 = ☐