To add equal groups
Year2 Spicy Challenge 23/2/2021

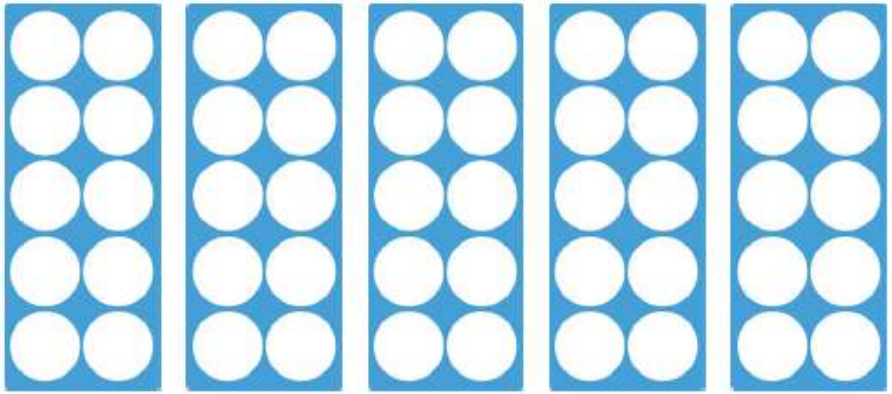

Look at Laura's groups.

She wrote a calculation to find the total of her groups.

$5 + 5 + 5 + 5 + 5 = 25$

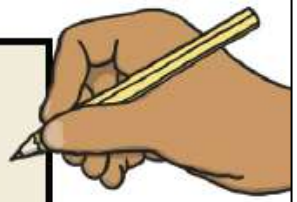

Do you agree with Laura's calculation?

Explain your answer.

How could you represent Laura's calculation?

Solve these puzzles and write a repeated addition calculation for each one.

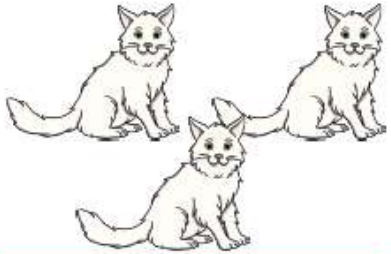

How many legs do three cats have?

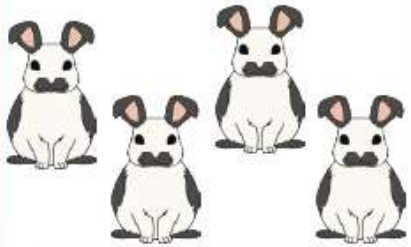

How many ears do four rabbits have?

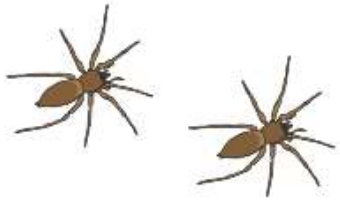

How many legs do two spiders have?

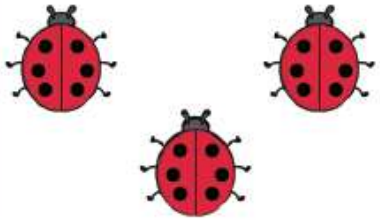

How many spots do three ladybirds have?

Can you write your own problem like this for your friends to solve?