Recognise time to the hour

Draw a line to match the clocks to the times.

Fluency and precision

1

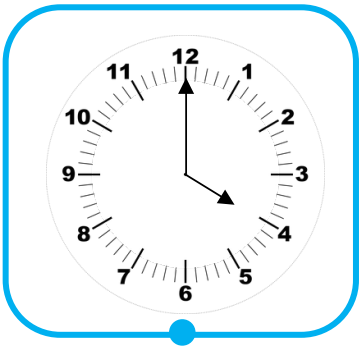

9 o' clock

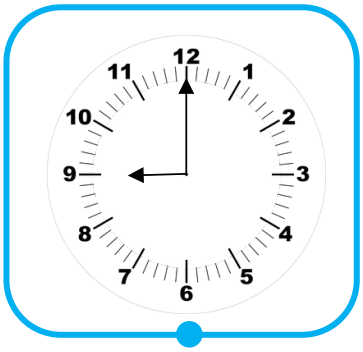

12 o' clock

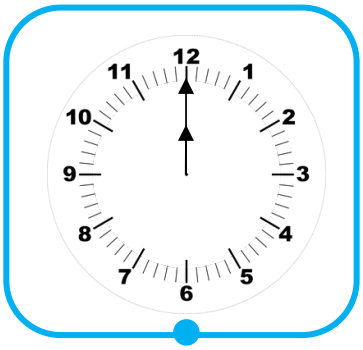

4 o' clock

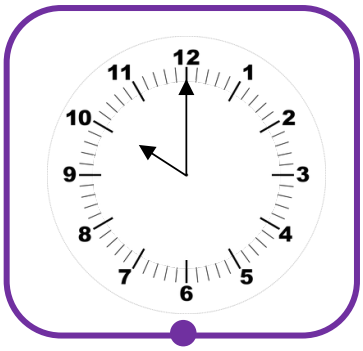

3 o' clock

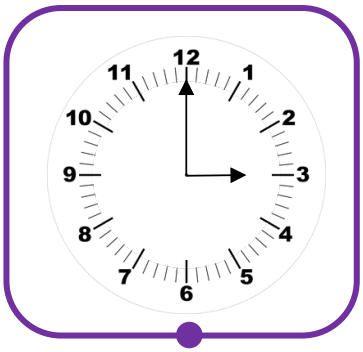

10 o' clock

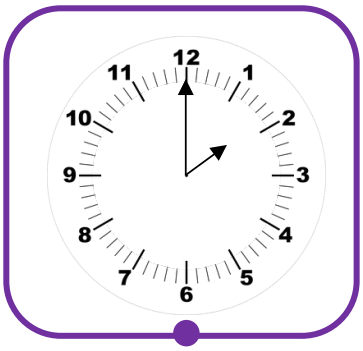

2 o' clock

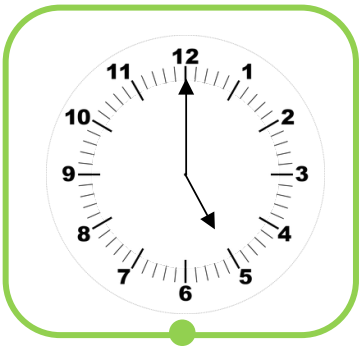

1 o' clock

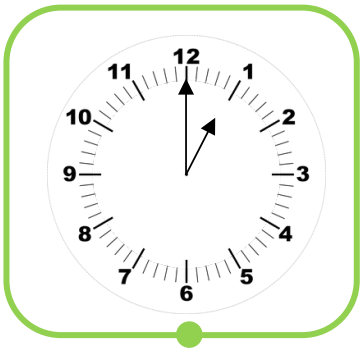

8 o' clock

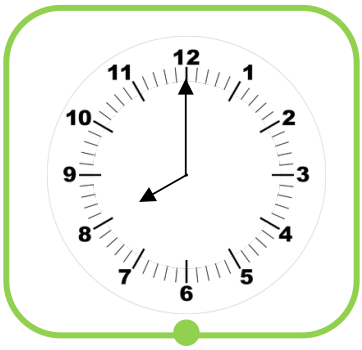

5 o' clock

Recognise time to the hour

Fluency and precision

1

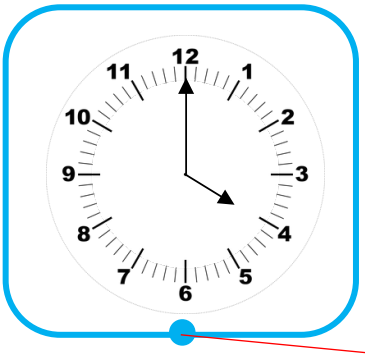

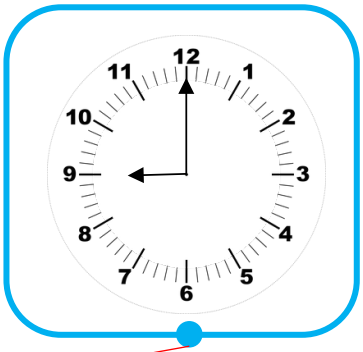

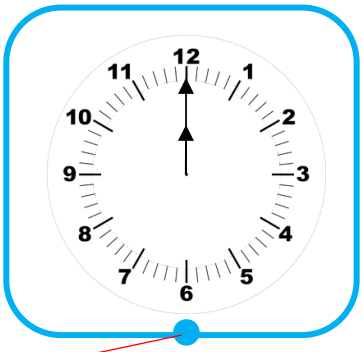

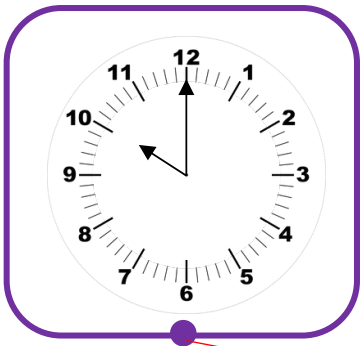

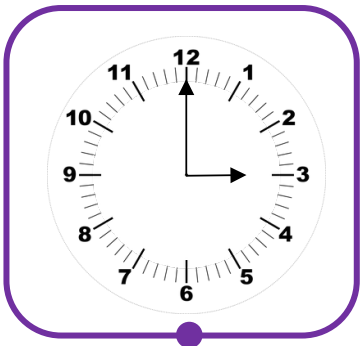

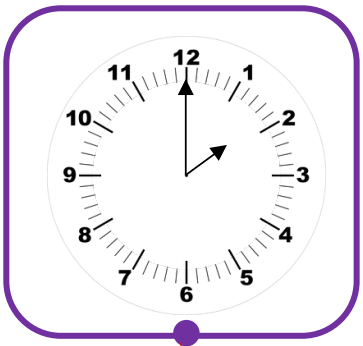

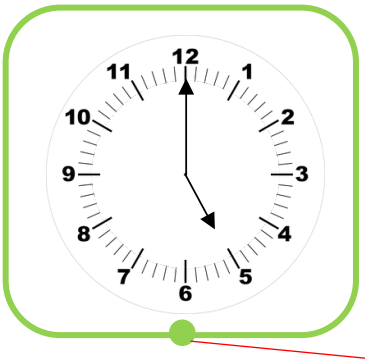

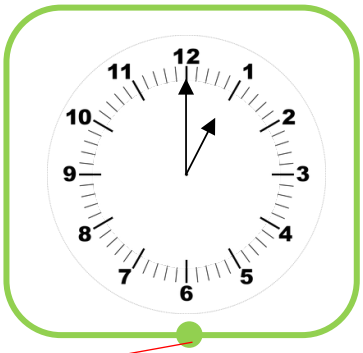

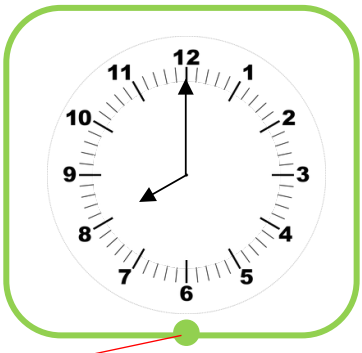

Draw a line to match the clocks to the times.

Answers

9 o' clock

12 o' clock

4 o' clock

3 o' clock

10 o' clock

2 o' clock

1 o' clock

8 o' clock

5 o' clock

Recognise time to the hour

Fluency and precision

1

Draw a line to match the clocks to the times.

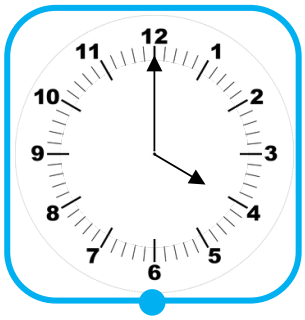

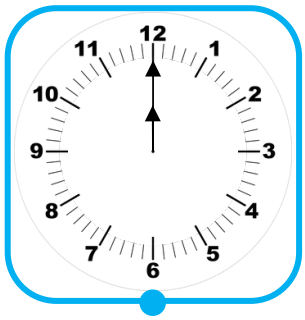

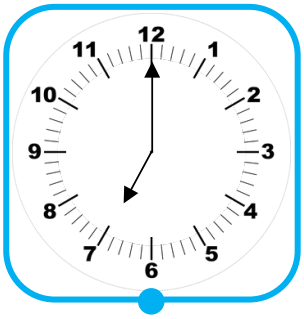

9 o' clock | 12 o' clock | 4 o' clock | 7 o' clock

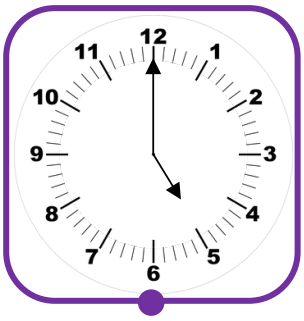

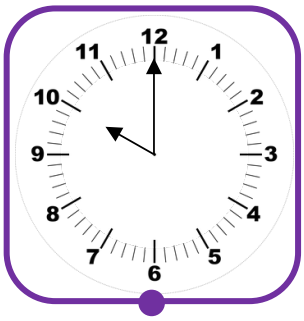

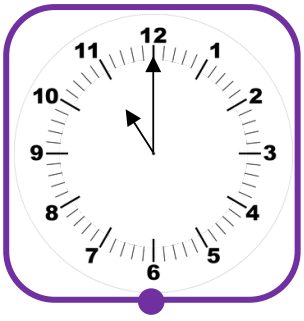

11 o' clock | 2 o' clock | 5 o' clock | 10 o' clock

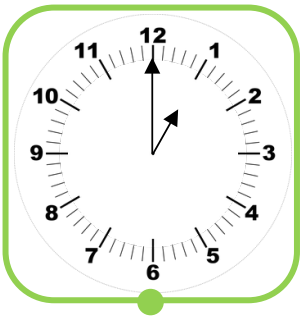

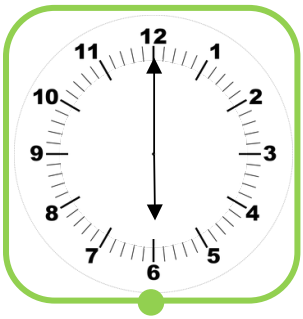

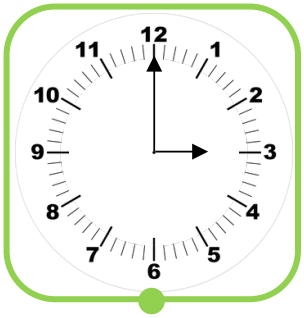

12 o' clock | 3 o' clock | 1 o' clock | 6 o' clock

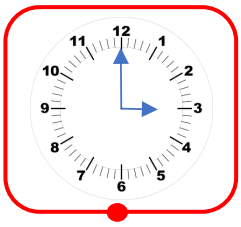

12 o' clock

Lee has matched this clock and time. Is he correct?
Discuss or write your answer.

Recognise time to the hour

Fluency and precision

1

Draw a line to match the clocks to the times.

Answers

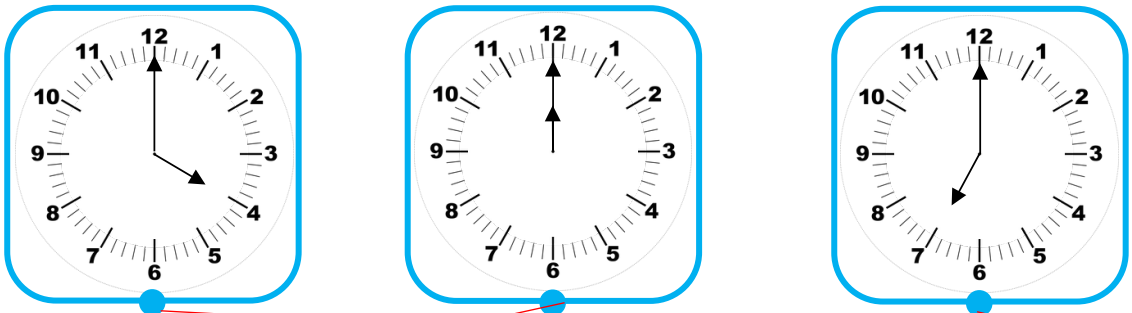

9 o' clock | 12 o' clock | 4 o' clock | 7 o' clock

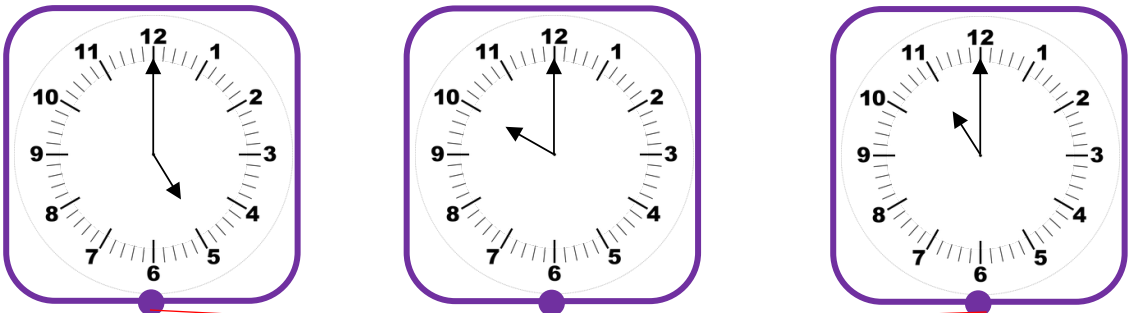

11 o' clock | 2 o' clock | 5 o' clock | 10 o' clock

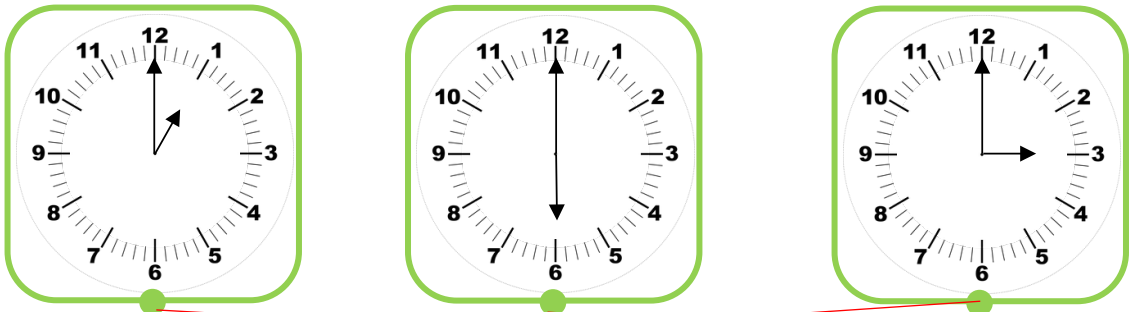

12 o' clock | 3 o' clock | 1 o' clock | 6 o' clock

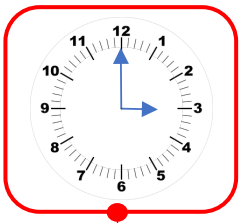

12 o' clock

Lee has matched this clock and time. Is he correct?
Discuss or write your answer.

No, because this time says 3 o' clock.

Recognise time to the hour

Fluency and precision

1

Draw a line to match the **correct** clocks to the times.
There are some incorrect times! Discuss why they are incorrect.

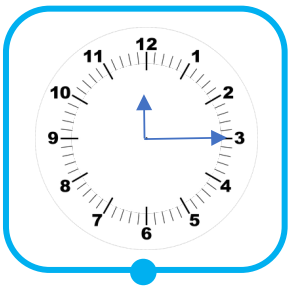

9 o' clock

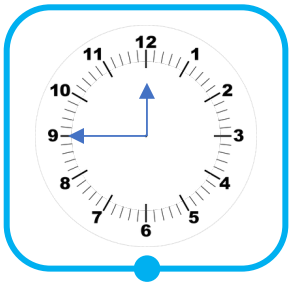

3 o' clock

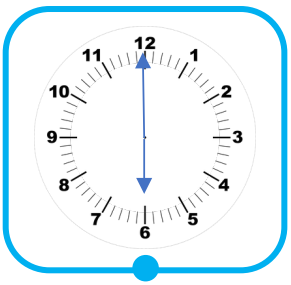

7 o' clock

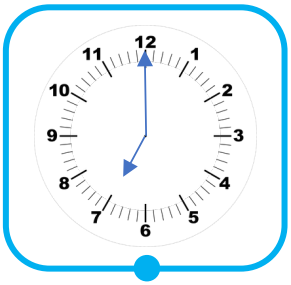

6 o' clock

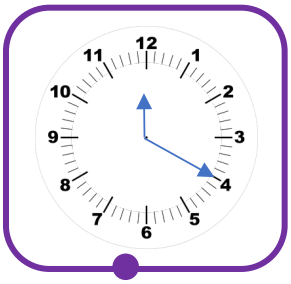

4 o' clock

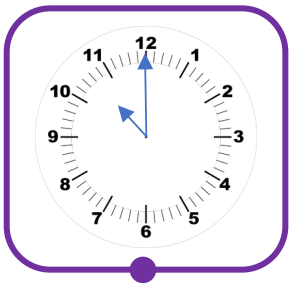

11 o' clock

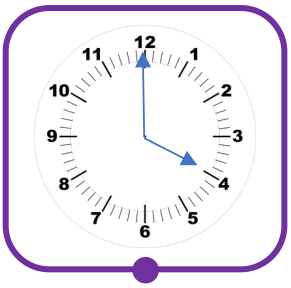

12 o' clock

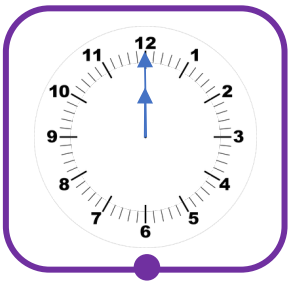

2 o' clock

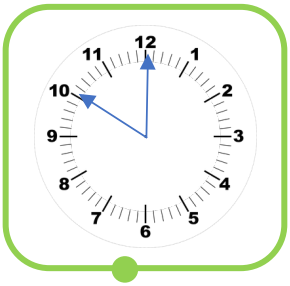

1 o' clock

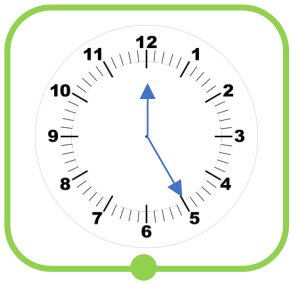

5 o' clock

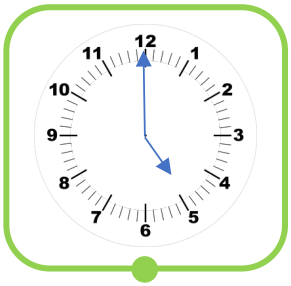

8 o' clock

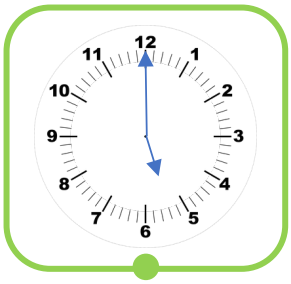

10 o' clock

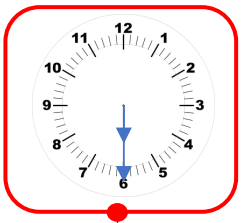

6 o' clock

Lee has drawn this clock and matched it to this time. Is he correct?
Discuss or write your answer.

Recognise time to the hour

Fluency and precision

1

Draw a line to match the **correct** clocks to the times.
There are some incorrect times! Discuss why they are incorrect.

Answers

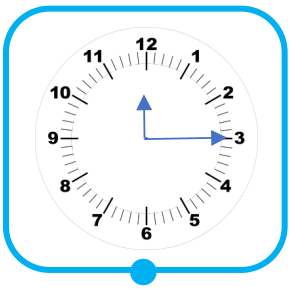
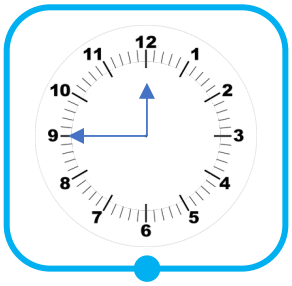
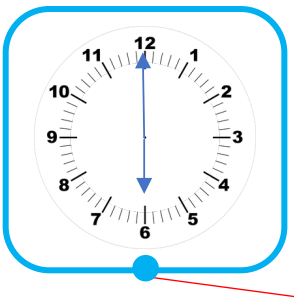
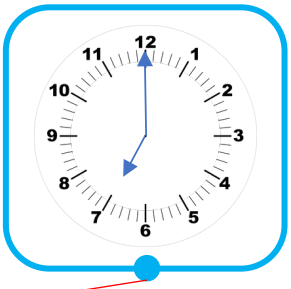

9 o' clock | 3 o' clock | 7 o' clock | 6 o' clock

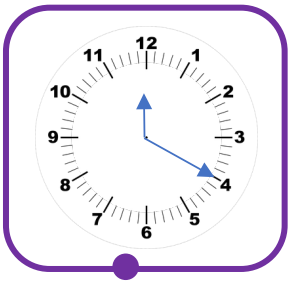
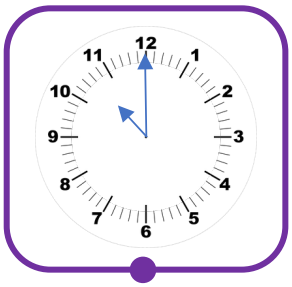
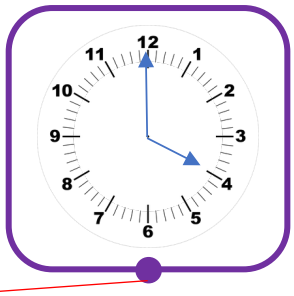
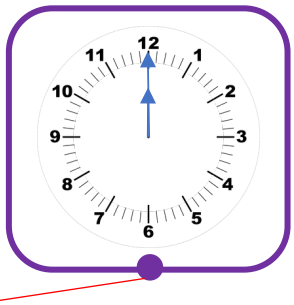

4 o' clock | 11 o' clock | 12 o' clock | 2 o' clock

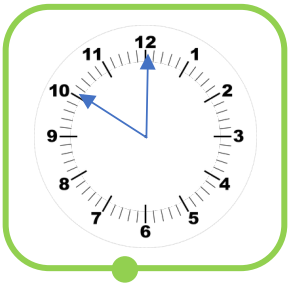
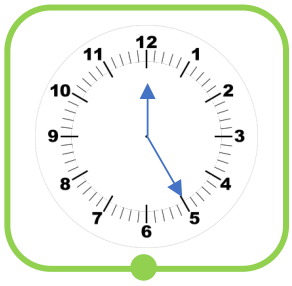
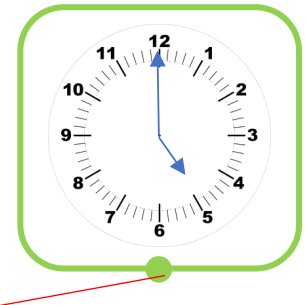
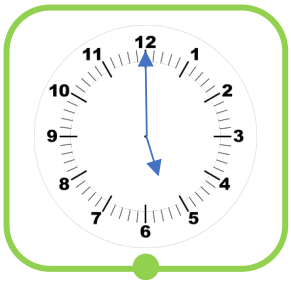

1 o' clock | 5 o' clock | 8 o' clock | 10 o' clock

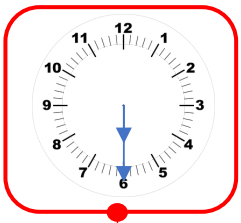

6 o' clock

Lee has drawn this clock and matched it to this time. Is he correct?
Discuss or write your answer.

No, because the minute hand needs to be on the 12.