




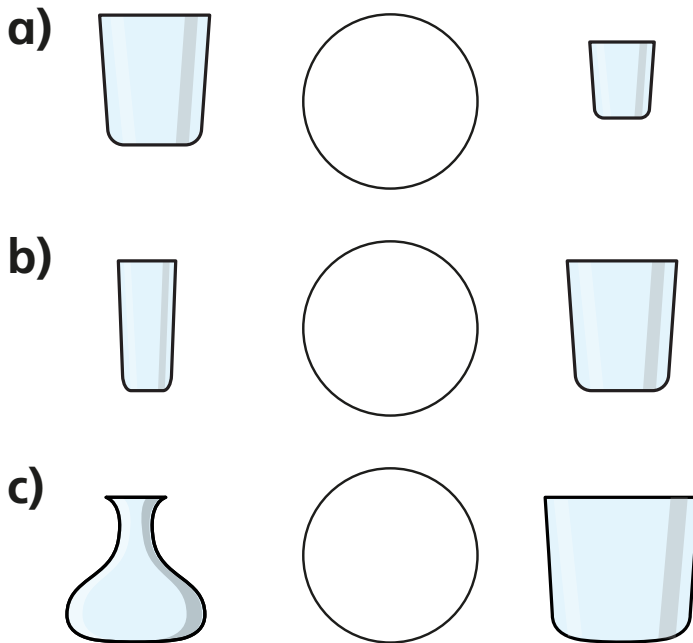


Compare capacity

I How many glasses of water will fit in each jug?
Match the jugs to the glasses.



2 Write $<$, $>$ or $=$ to compare the capacity of the containers.



3 8 glasses of water fill 1 jug.

3 jugs of water fill 1 bucket.

Which group of containers holds more water?

Tick your answer.

