DIVIDE 2-DIGITS BY 1-DIGIT (1)

White Rose Maths

GET READY

White Rose Maths

1) Complete the calculations

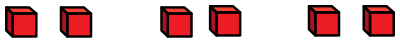

$6 \div 3 =$

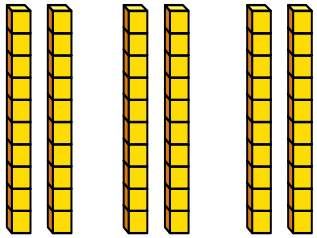

$60 \div 3 =$

2) Complete the calculations

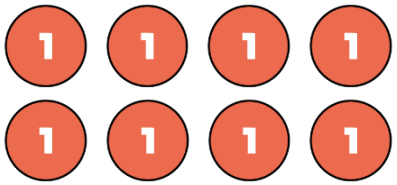

$8 \div 2 =$

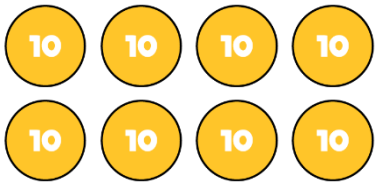

$80 \div 2 =$

3) Partition each number into tens and ones.

24

42

48

1) Complete the calculations

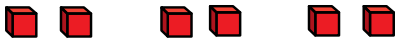

$6 \div 3 = 2$

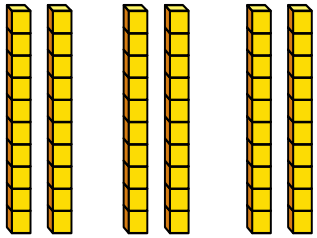

$60 \div 3 = 20$

2) Complete the calculations

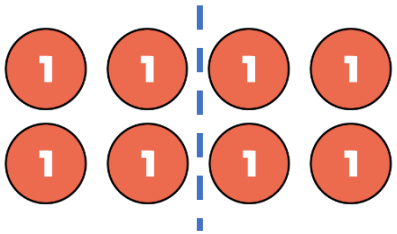

$8 \div 2 = 4$

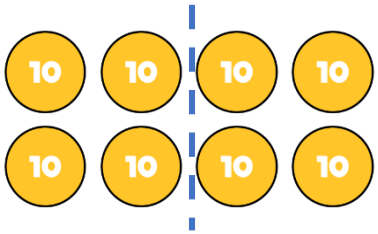

$80 \div 2 = 40$

3) Partition each number into tens and ones.

24

20 4

42

40 2

48

40 8

LET'S LEARN

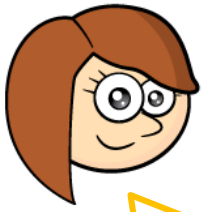

There are 4 counters in each group.

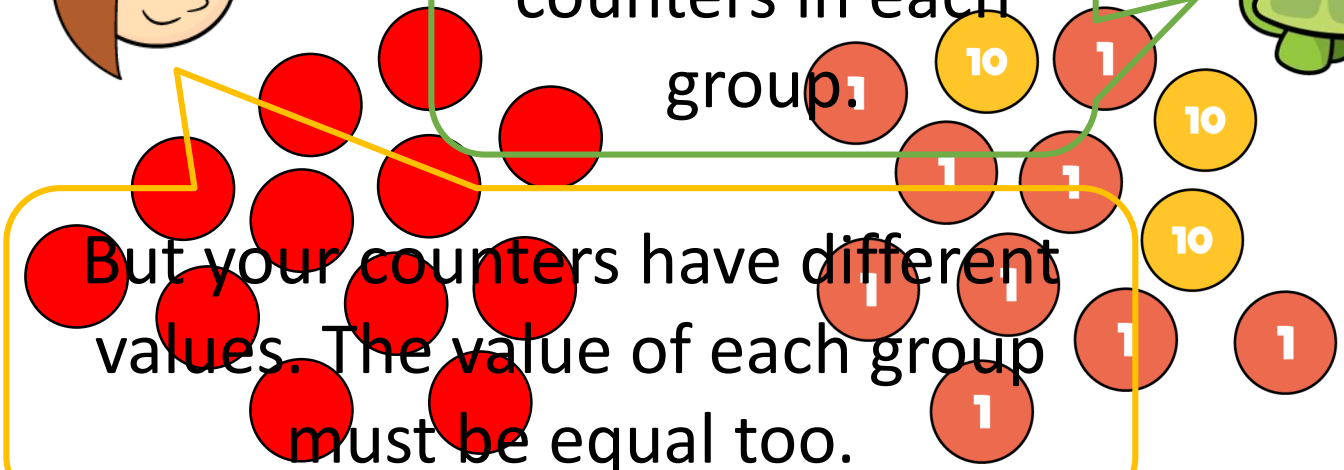

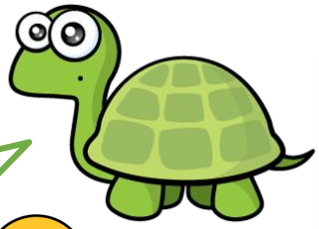

But your counters have different values. The value of each group must be equal too.

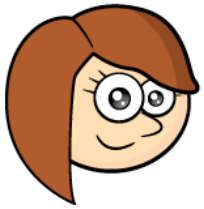

$39 \div 3 = 13$

Tens	Ones

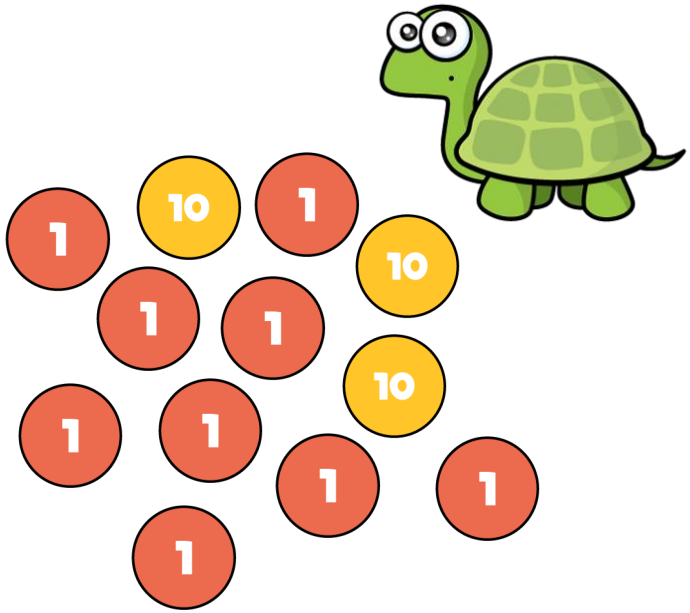

$84 \div 4 =$ 21

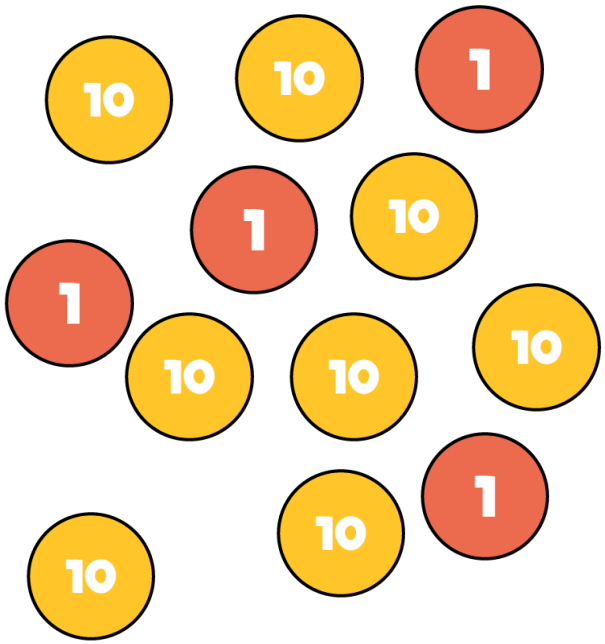

Have a think

Tens	Ones

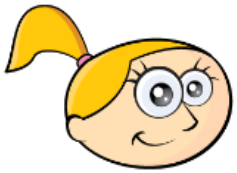

$39 \div 3 = 13$

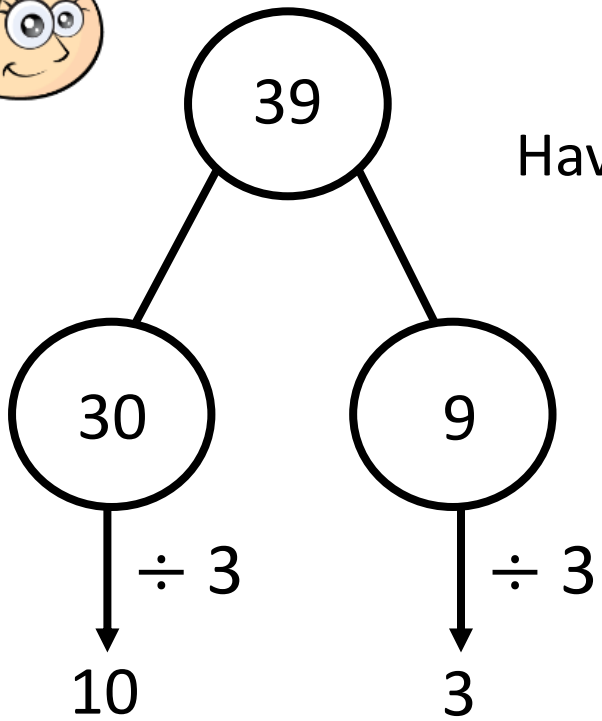

$10 + 3 = 13$

$96 \div 3 = 32$

Have

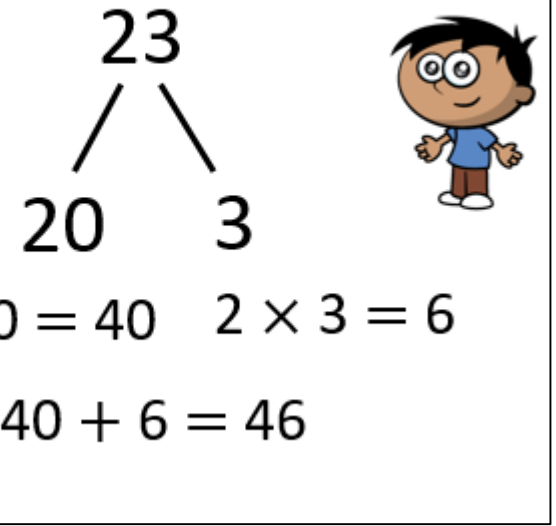

Calculate 2×23

30 2

$30 + 2 = 32$

YOUR TURN

Have a go at questions 1 - 6 on the worksheet

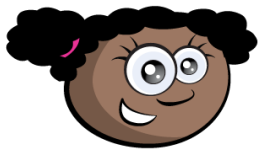

Have a think

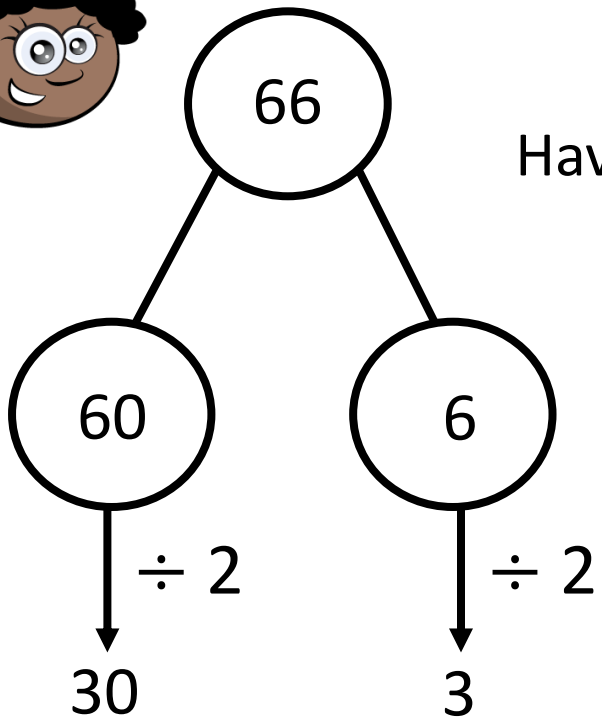

$30 + 3 = 33$

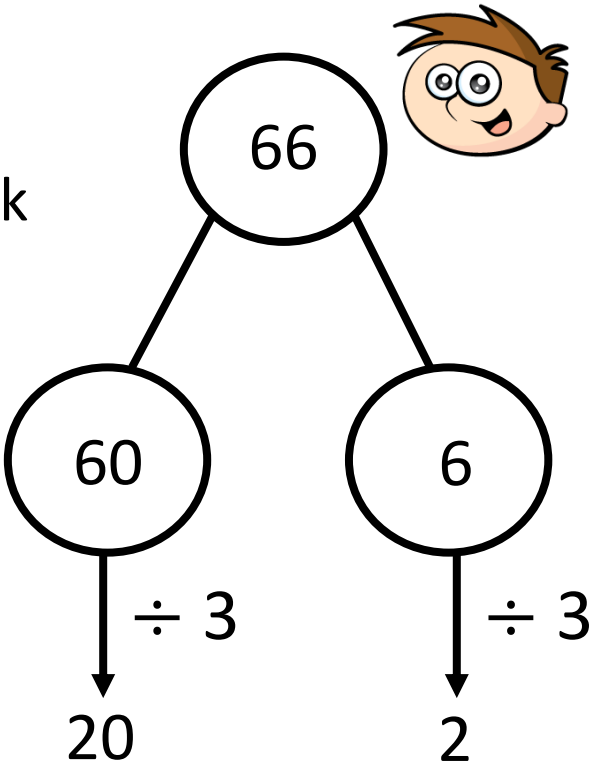

$20 + 2 = 22$

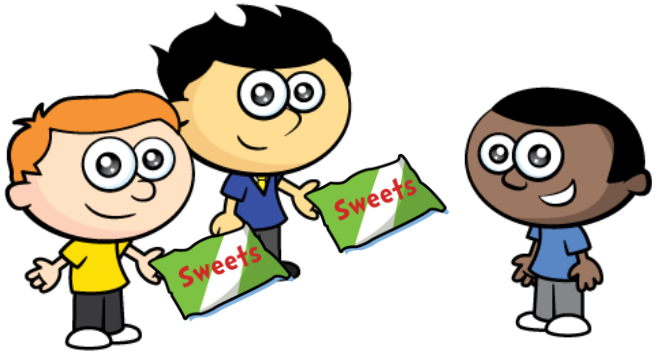

Ron and Jack each have a packet of sweets.
There are 18 sweets in each packet.

They want to share the sweets equally with Mo.

How many sweets will each boy have?

Have a think

Ron and Jack each have a packet of sweets.
There are 18 sweets in each packet.

They want to share the sweets equally with Mo.

How many sweets will each boy have?

$$18 + 18 = 36$$

Each boy will have 12 sweets.

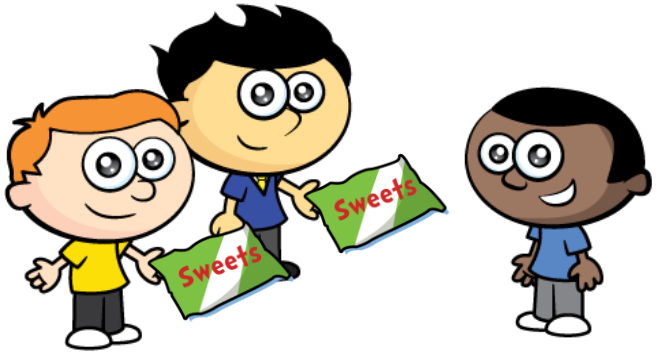

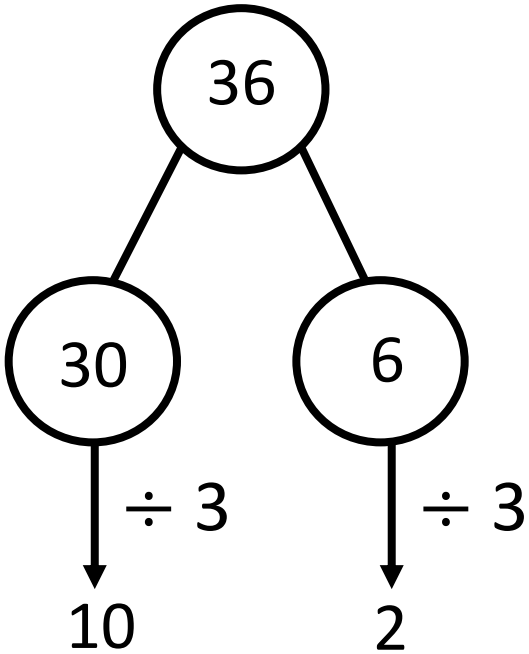

$$10 + 2 = 12$$

YOUR TURN

Have a go at the rest of the questions on the worksheet