Number Shape Number Bonds to 10 Missing Numbers

Use the number shapes to work out the missing number in each question.

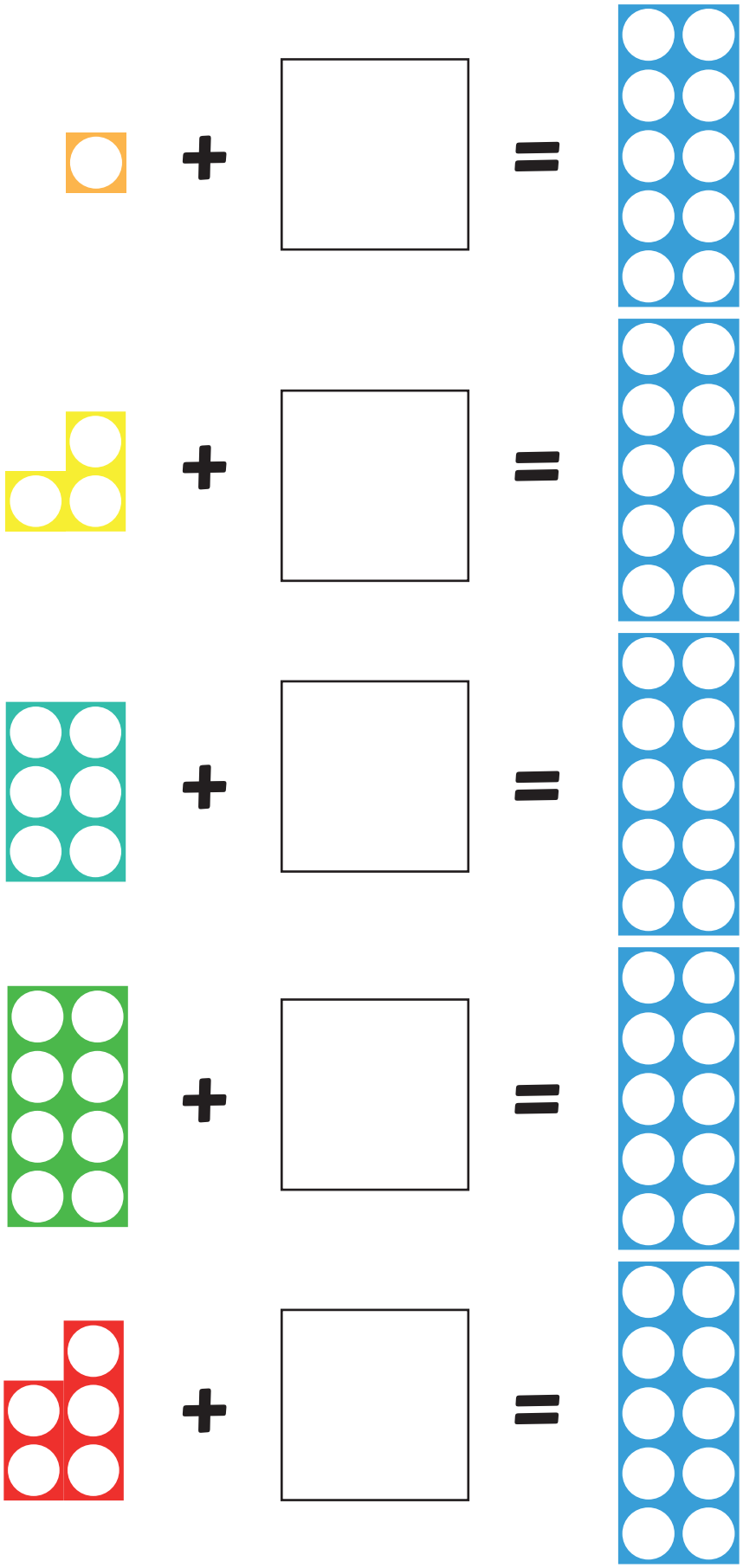

visit twinkl.com

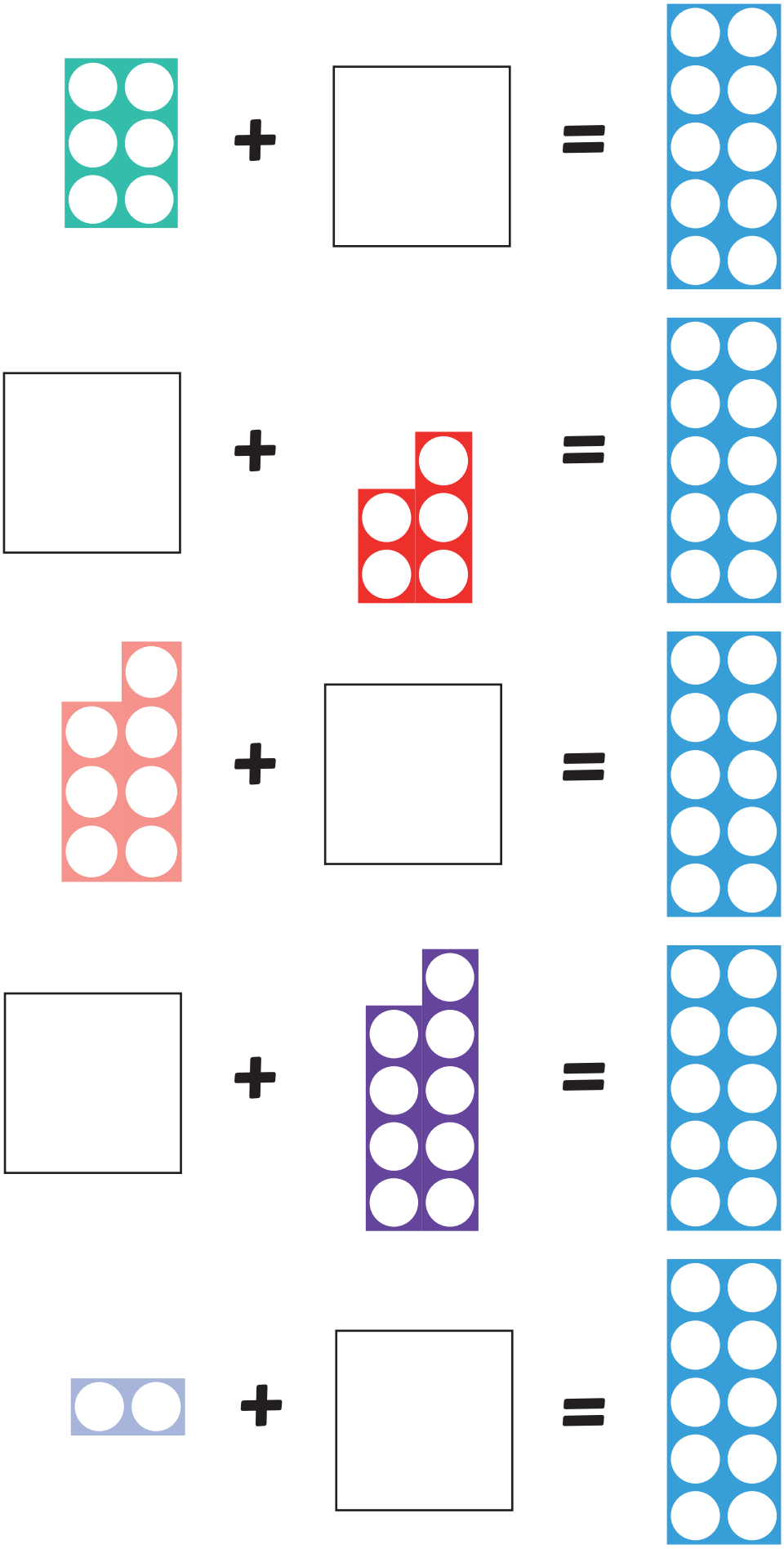

visit twinkl.com