Problems of the Day 2020

Day 4

1 What are the missing digits?

3	6	+	7	5	=	1	1	1

2

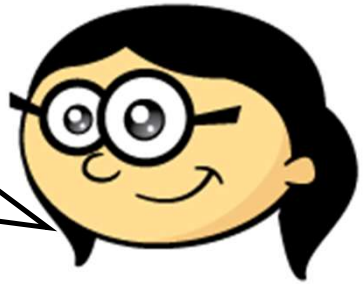

Annie and Ron each think of a number.

I'm thinking of the number 6

The product of their numbers is 762

Work out Ron's number.

762 ÷ 6 = 127

3

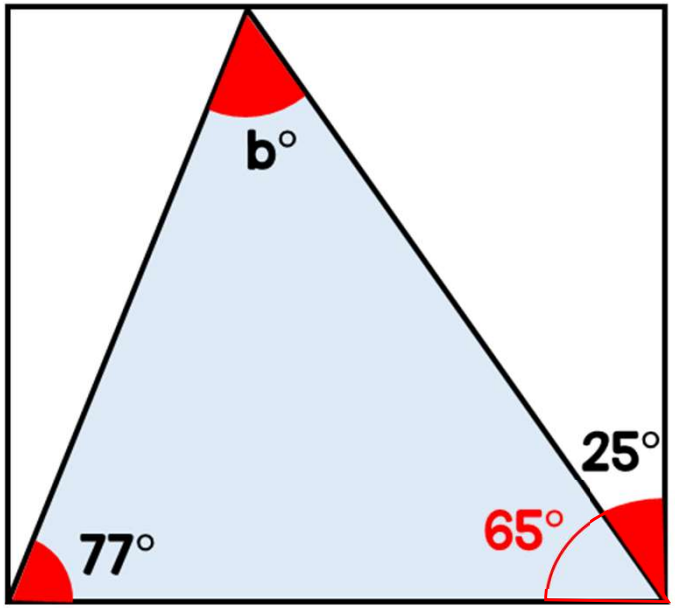

Find the size of angle b.

90 − 25 = 65

65 + 77 = 142
180 − 142 = 38

b = 38°

White Rose Maths